MATBEG

MATEMATİKSEL MUHAKEME SERİSİ

UZAMSAL MUHAKEME

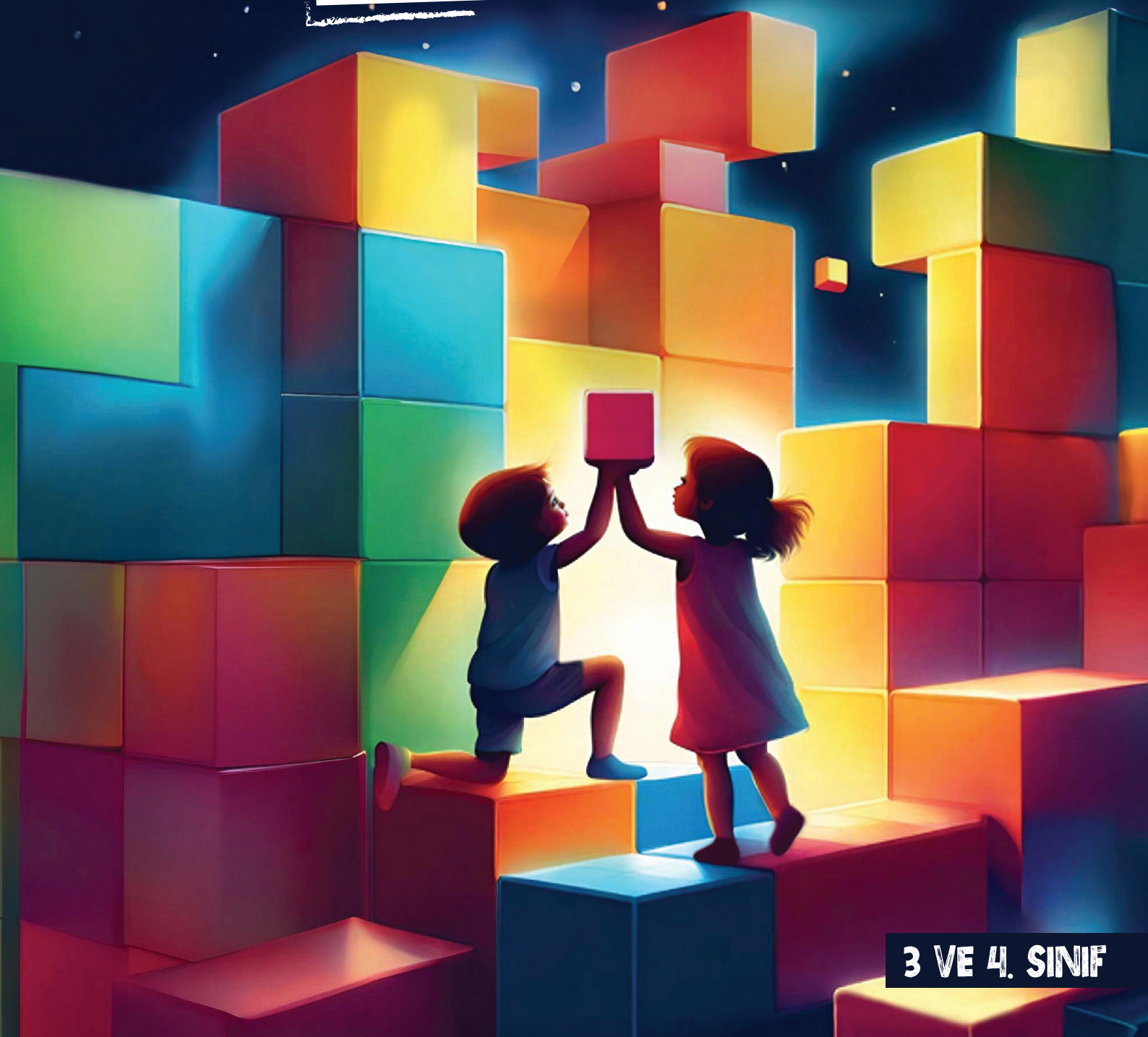

3 VE 4. SINIF

Problem 11

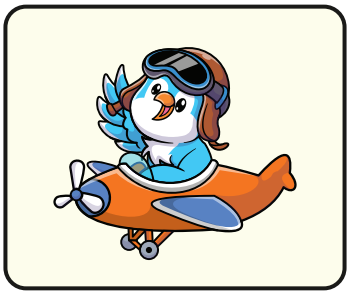

Aşağıdaki görsellerden hangisi verilen görsel ile aynıdır? İşaretleyiniz.

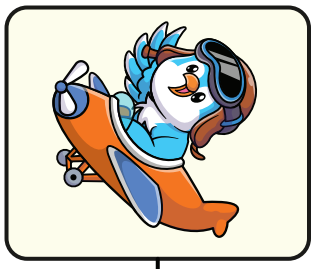

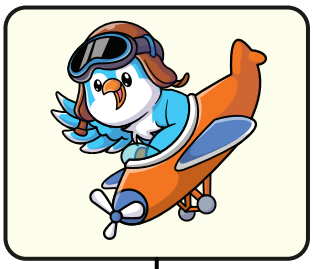

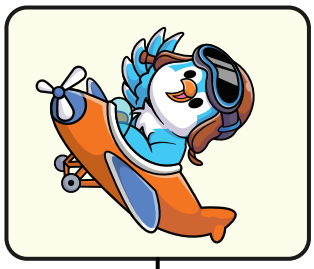

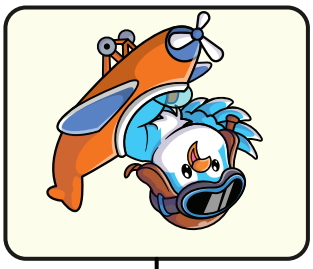

Problem 12

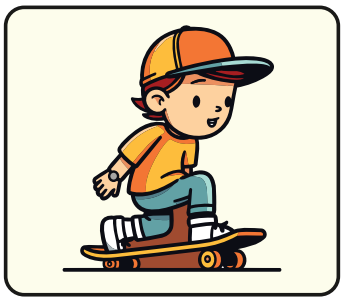

Aşağıdaki görsellerden hangisi verilen görsel ile aynıdır? İşaretleyiniz.

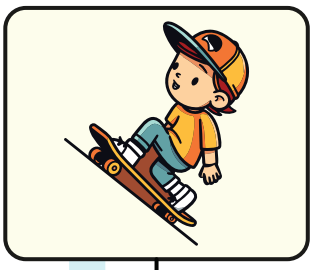

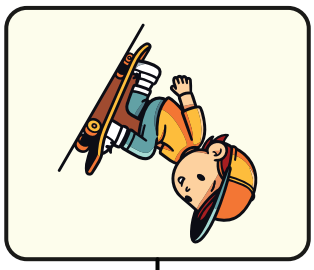

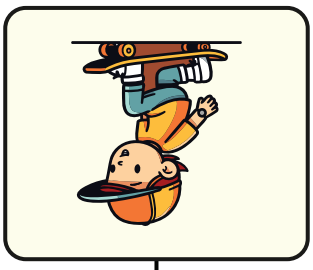

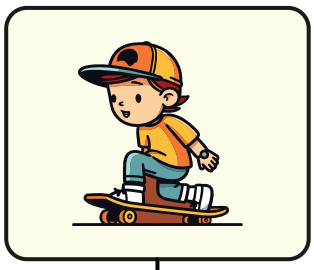

Problem 23

Boya Kalemi Kullanımı

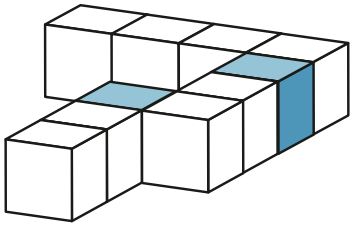

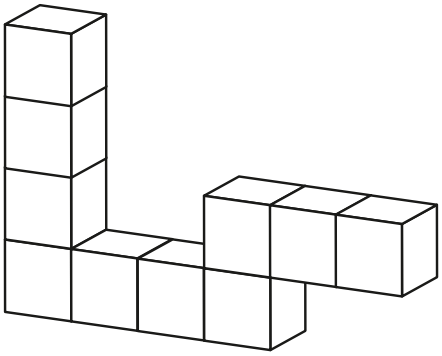

Yukarıda 8 beyaz ve 2 mavi küp ile oluşturulan bir yapı verilmiştir. Yapı aşağıdaki şekilde çevriliyor.
Mavi renkli küpleri boyayarak gösteriniz.

Problem 24

Boya Kalemi Kullanımı

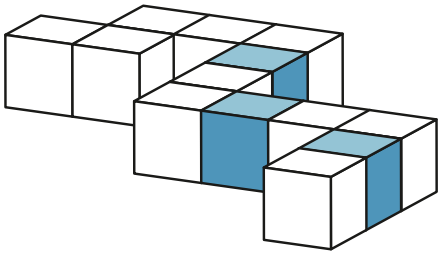

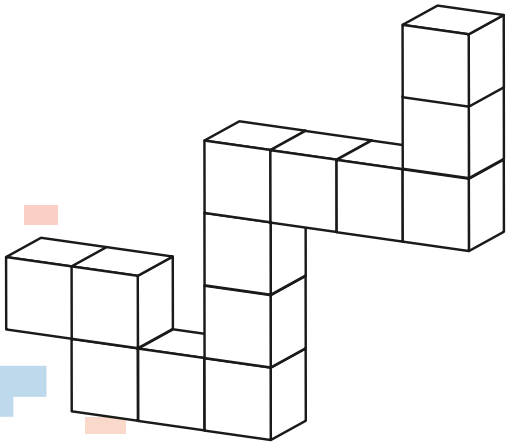

Yukarıda 10 beyaz ve 3 mavi küp ile oluşturulan bir yapı verilmiştir. Yapı aşağıdaki şekilde çevriliyor.
Mavi renkli küpleri boyayarak gösteriniz.

Problem 33

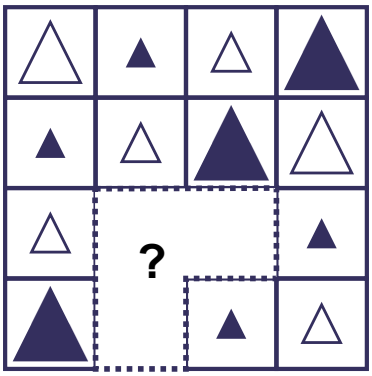

Görseldeki eksik parça hangisidir? İşaretleyiniz.

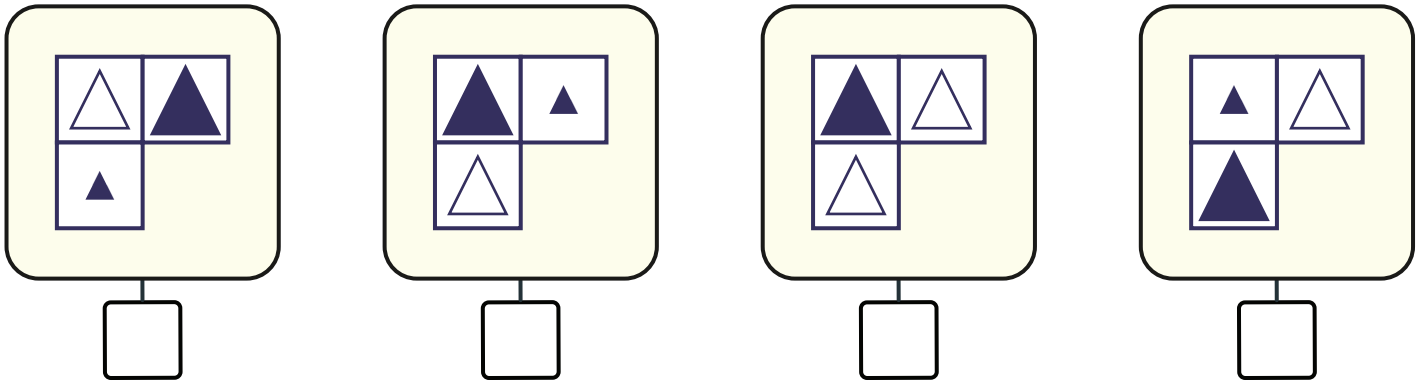

Problem 34

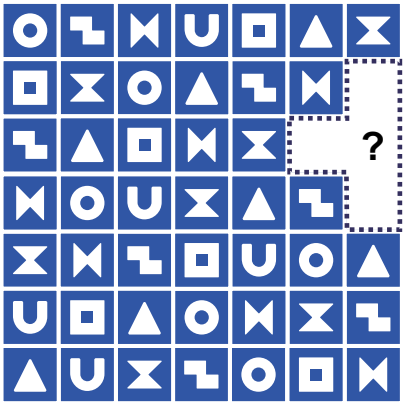

Görseldeki eksik parça hangisidir? İşaretleyiniz.

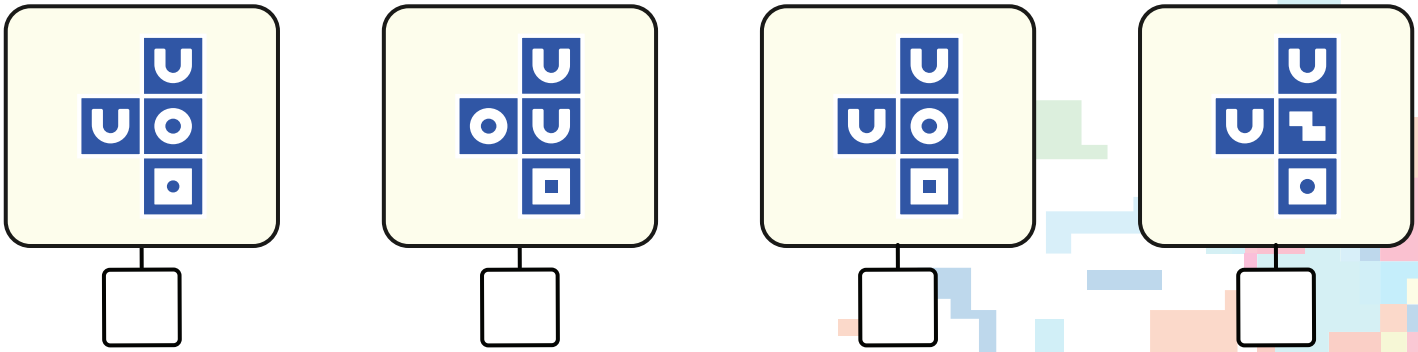

Problem 71

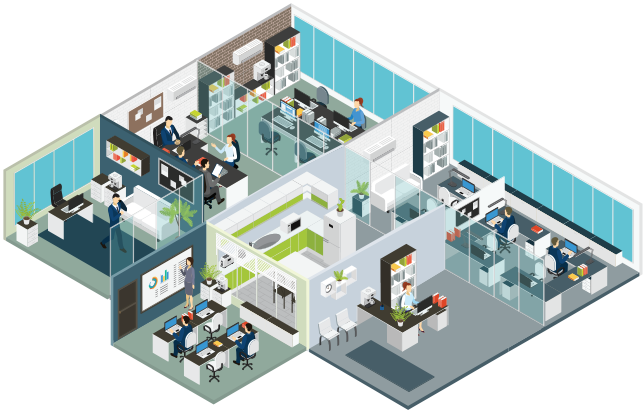

Verilen ofis planı hangisidir? İşaretleyiniz.

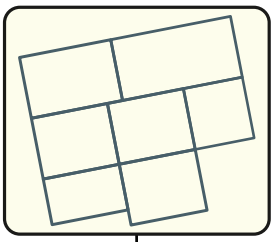

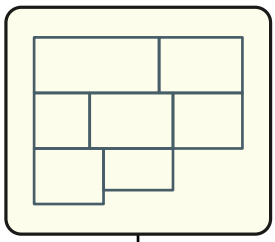

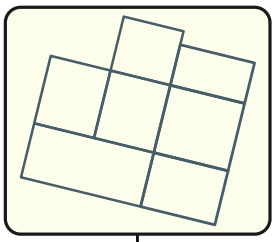

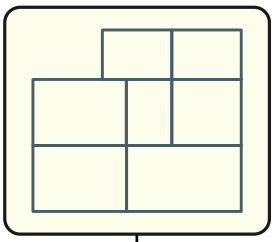

Problem 72

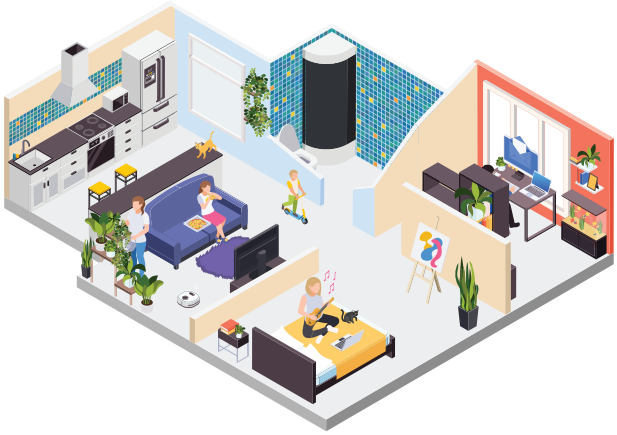

Verilen evin planı hangisidir? İşaretleyiniz.

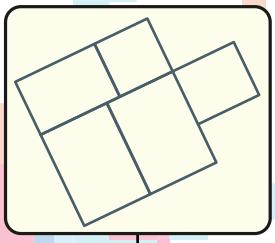

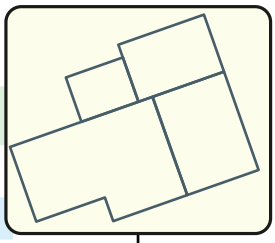

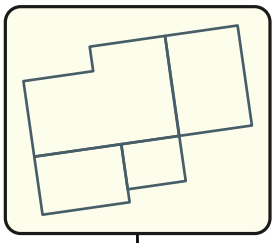

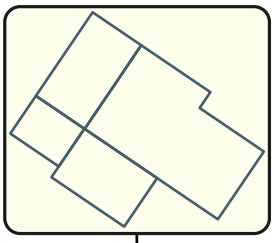

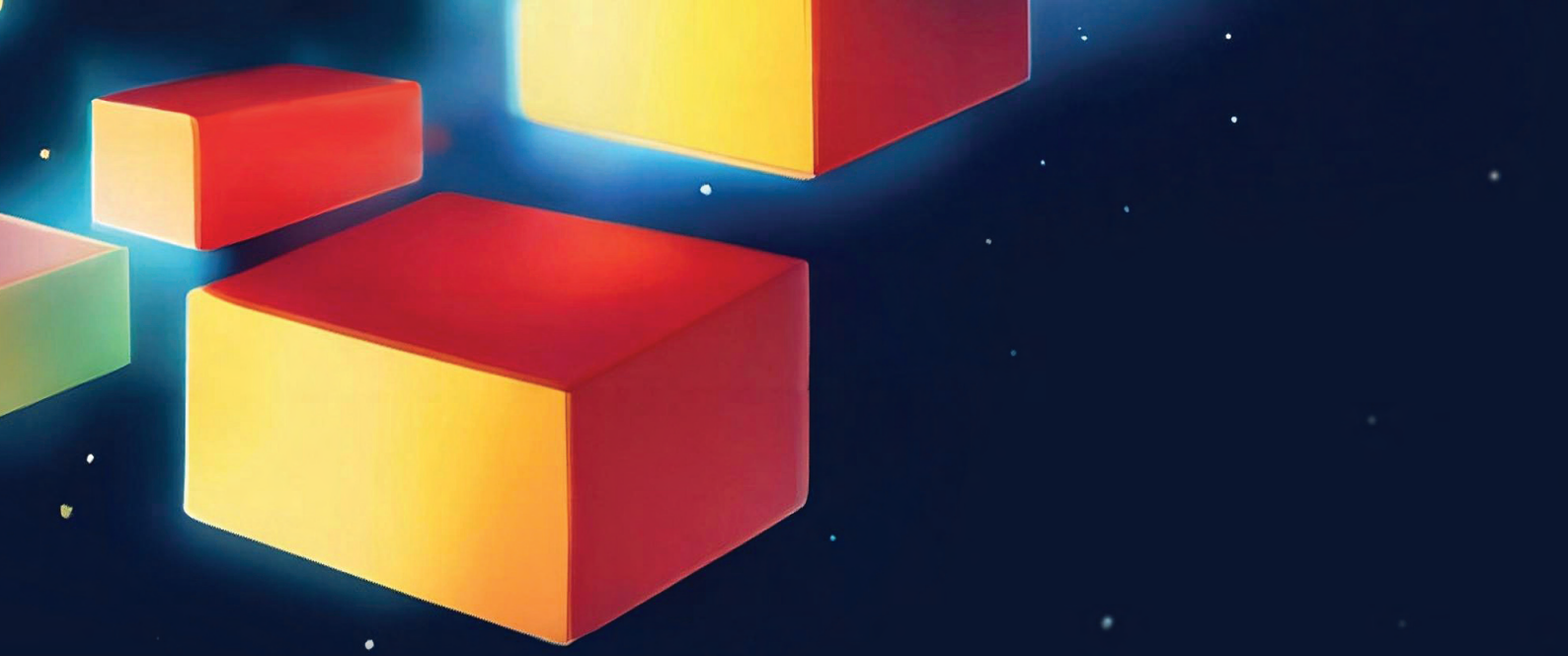

www.matbe9.com

9 786259 440804

/matbe9tr